あわせていくつ

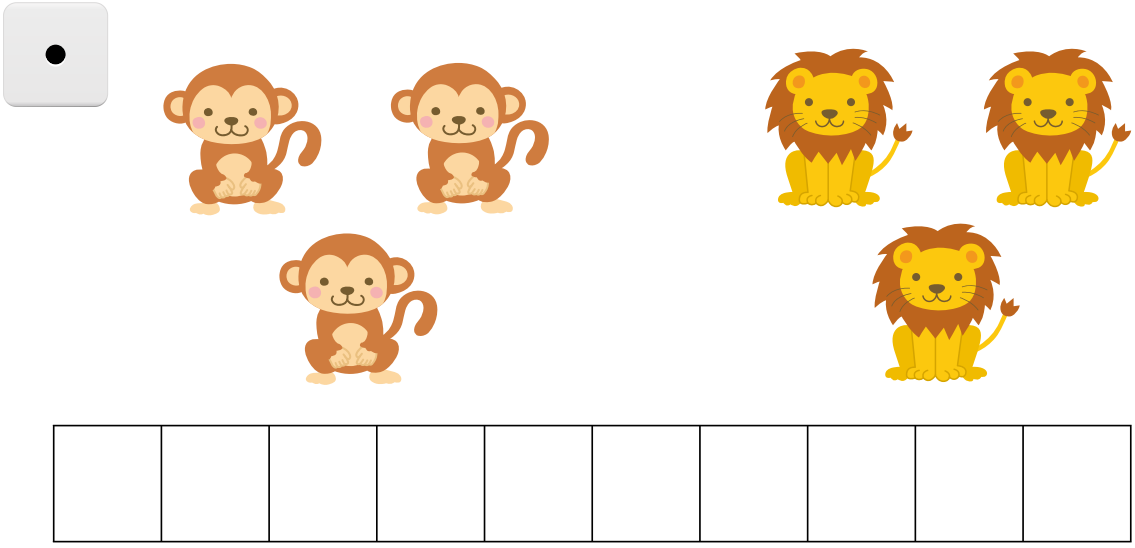

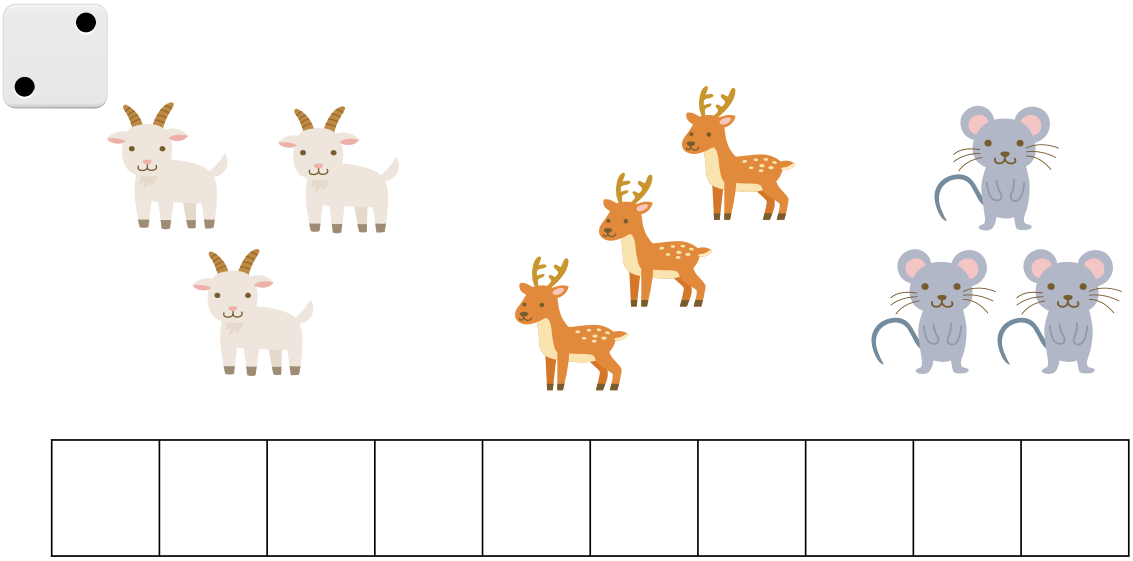

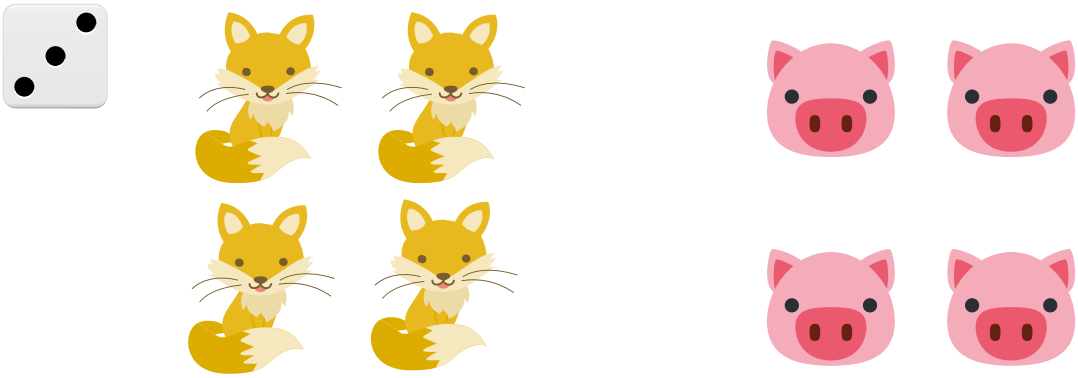

動物は合わせて何匹ですか。四角の中に赤色で丸をつけましょう。

あわせていくつ

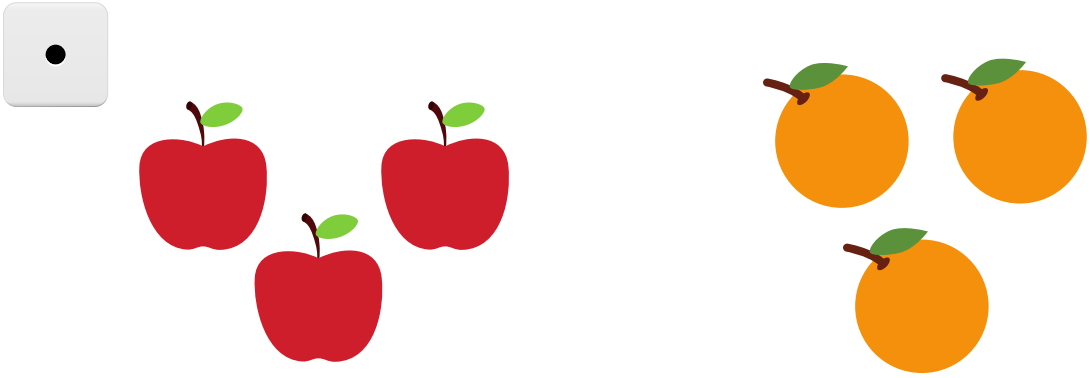

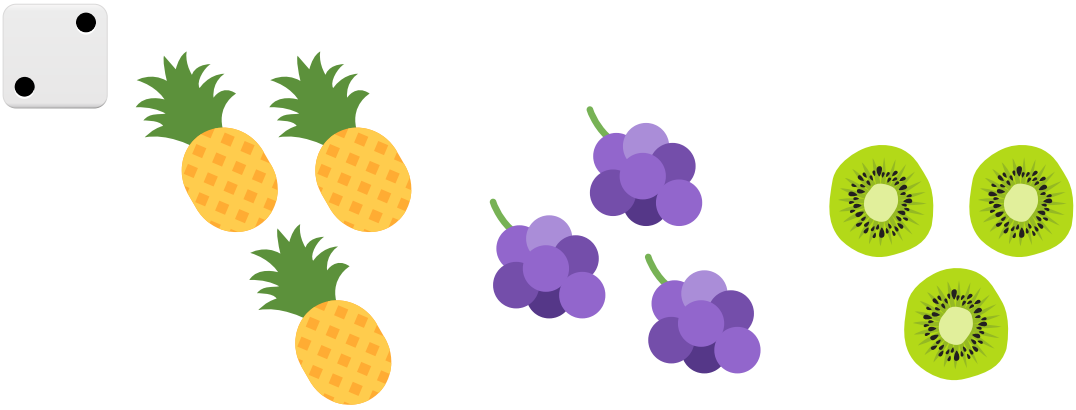

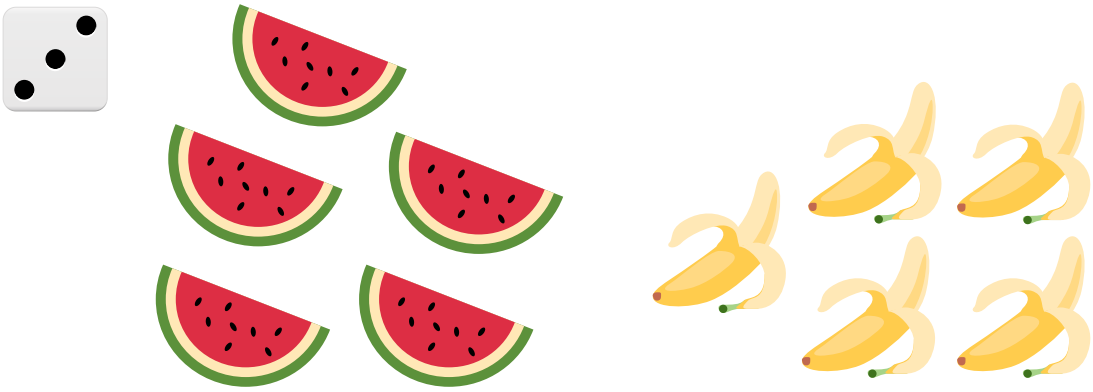

果物は合わせて何個ですか。四角の中に青色で丸をつけましょう。

あわせていくつ

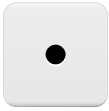

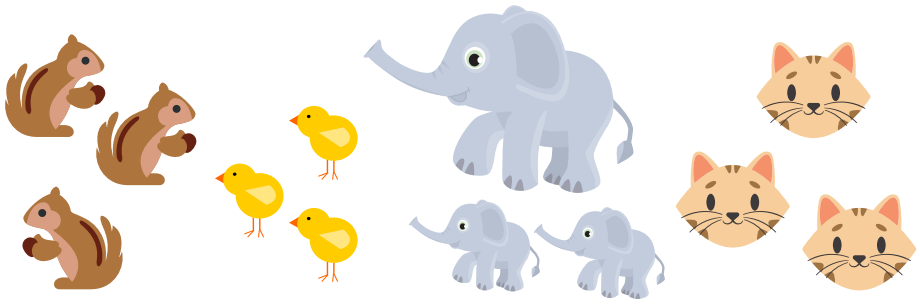

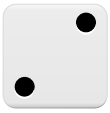

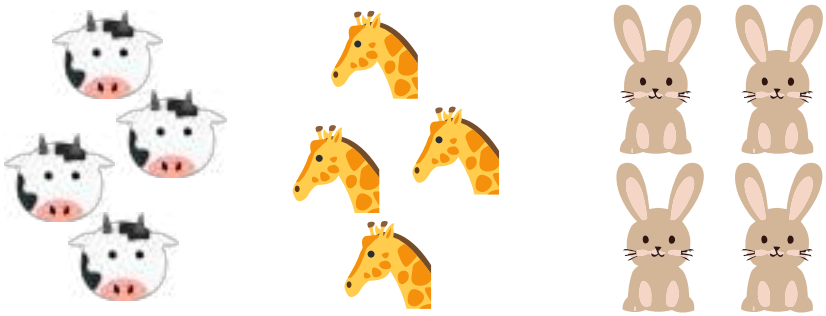

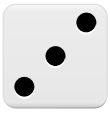

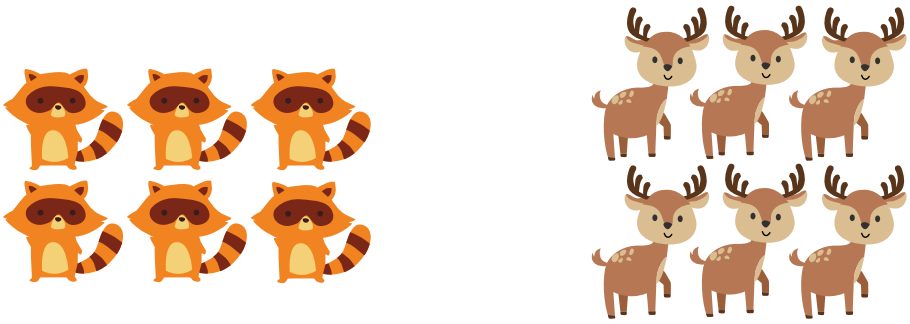

動物は合わせて何匹ですか。四角の中に赤色で丸をつけましょう。

あわせていくつ

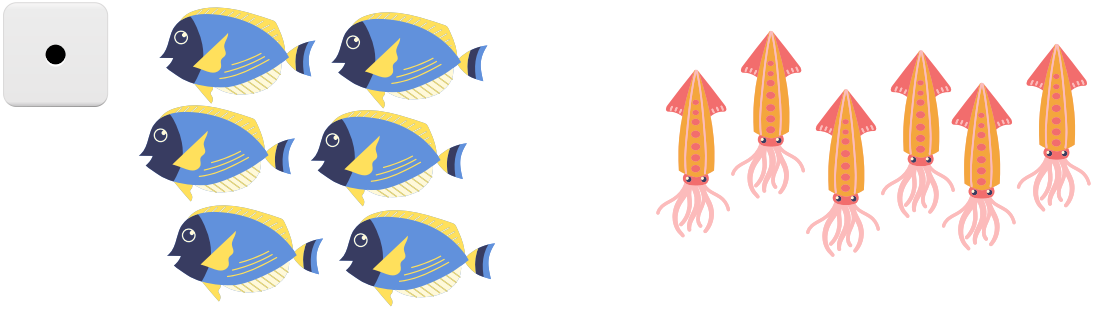

生き物は合わせて何匹ですか。四角の中に青色で丸をつけましょう。

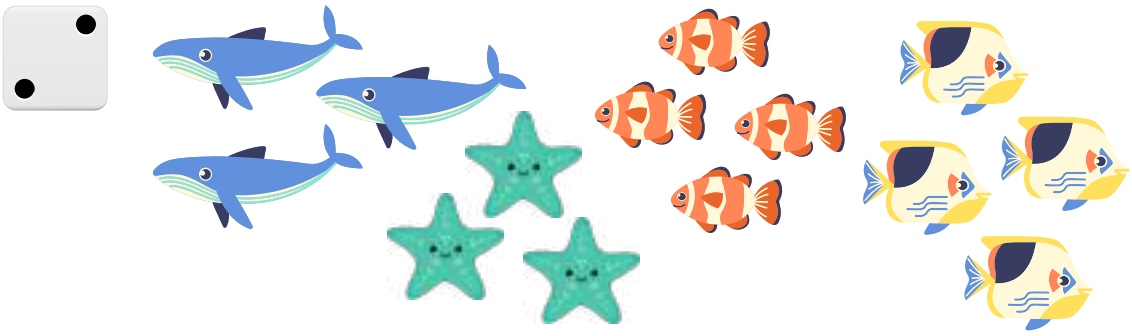

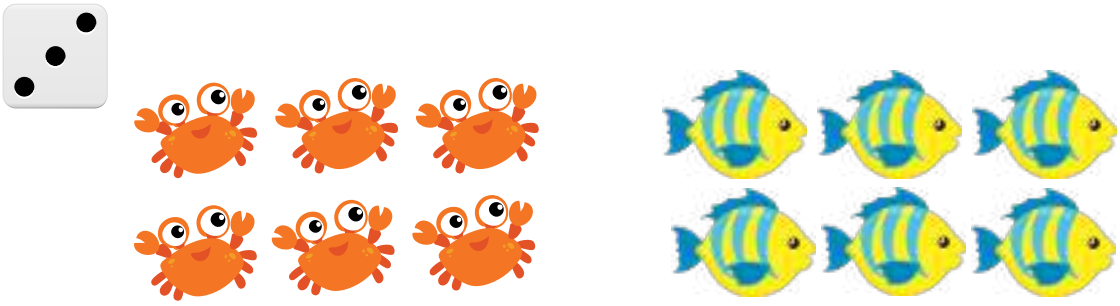

あわせていくつ

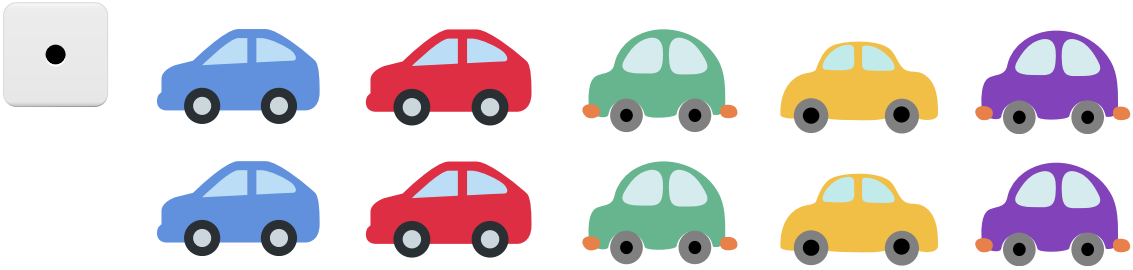

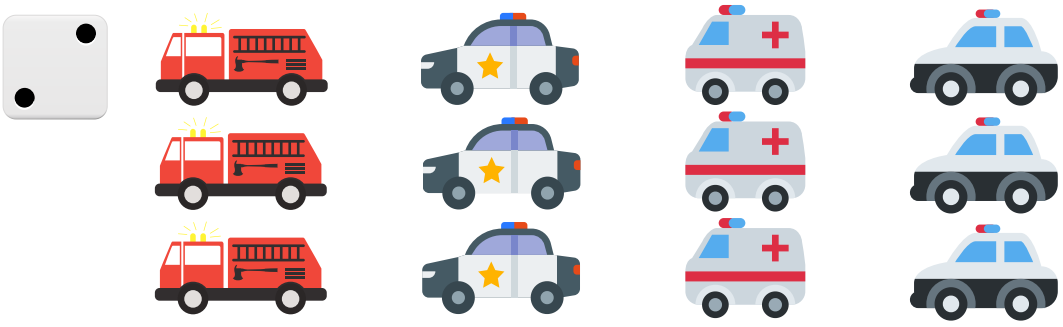

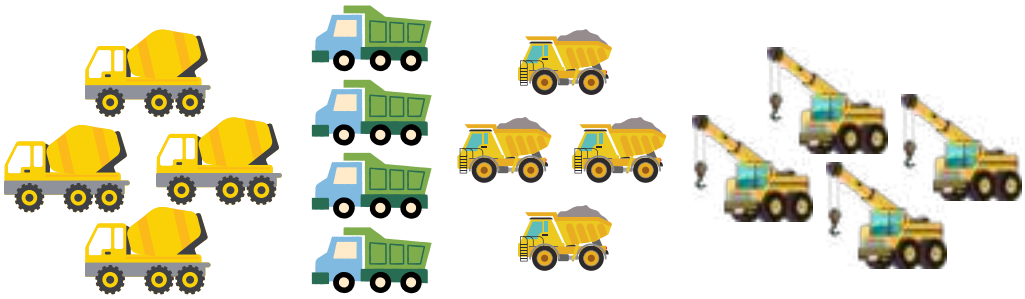

乗り物は合わせて何台ですか。四角の中に緑色で丸をつけましょう。

あわせていくつ

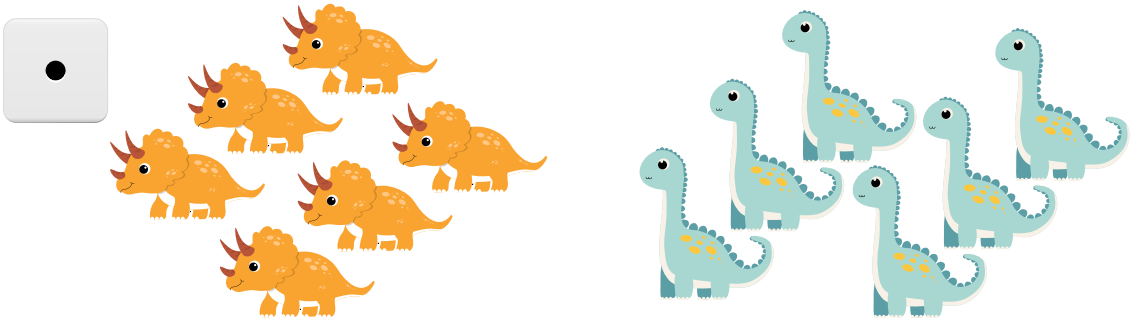

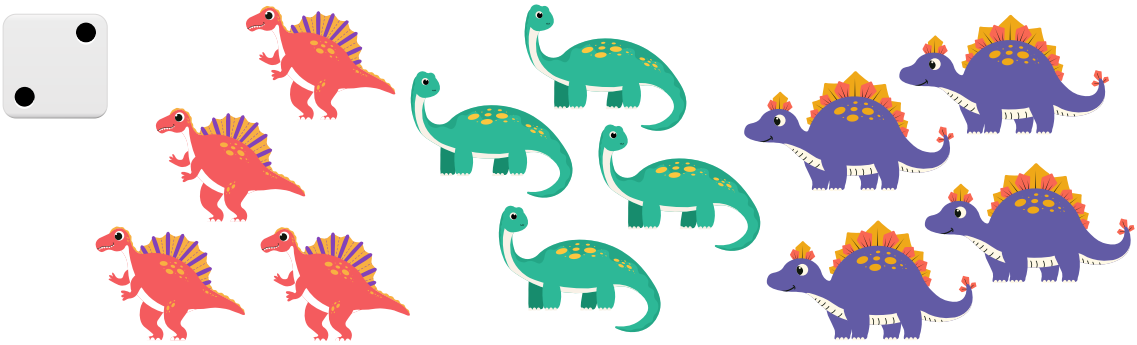

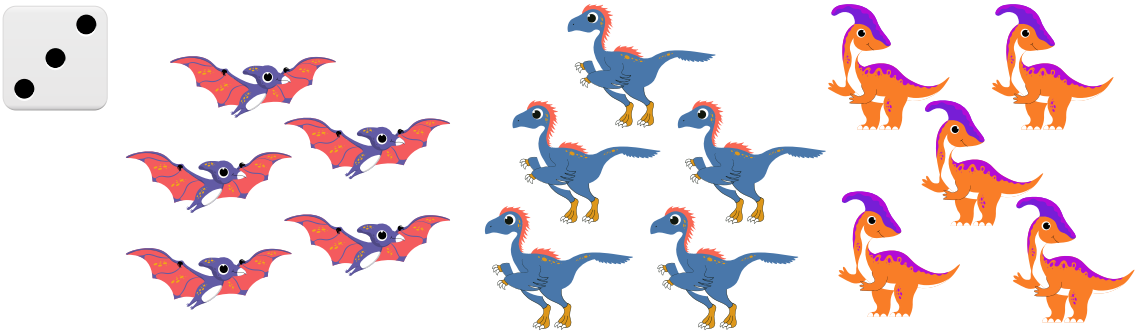

恐竜は合わせて何頭ですか。四角の中に青色で丸をつけましょう。

