くろまるをぬりましょう

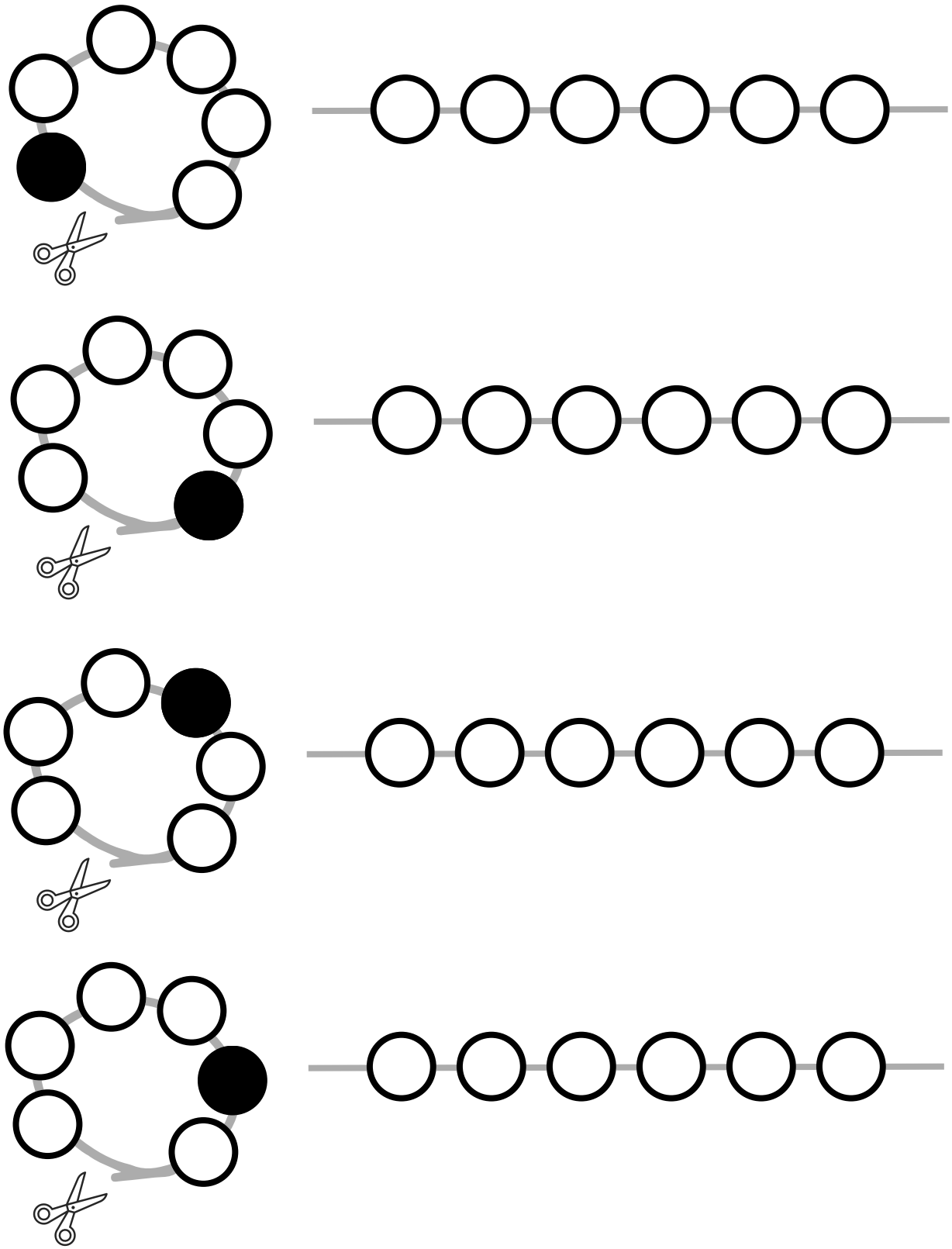

左の輪をハサミで切ったとき○と●の順番どうなりますか。
黒丸を鉛筆で塗りましょう。

くろまるをぬりましょう

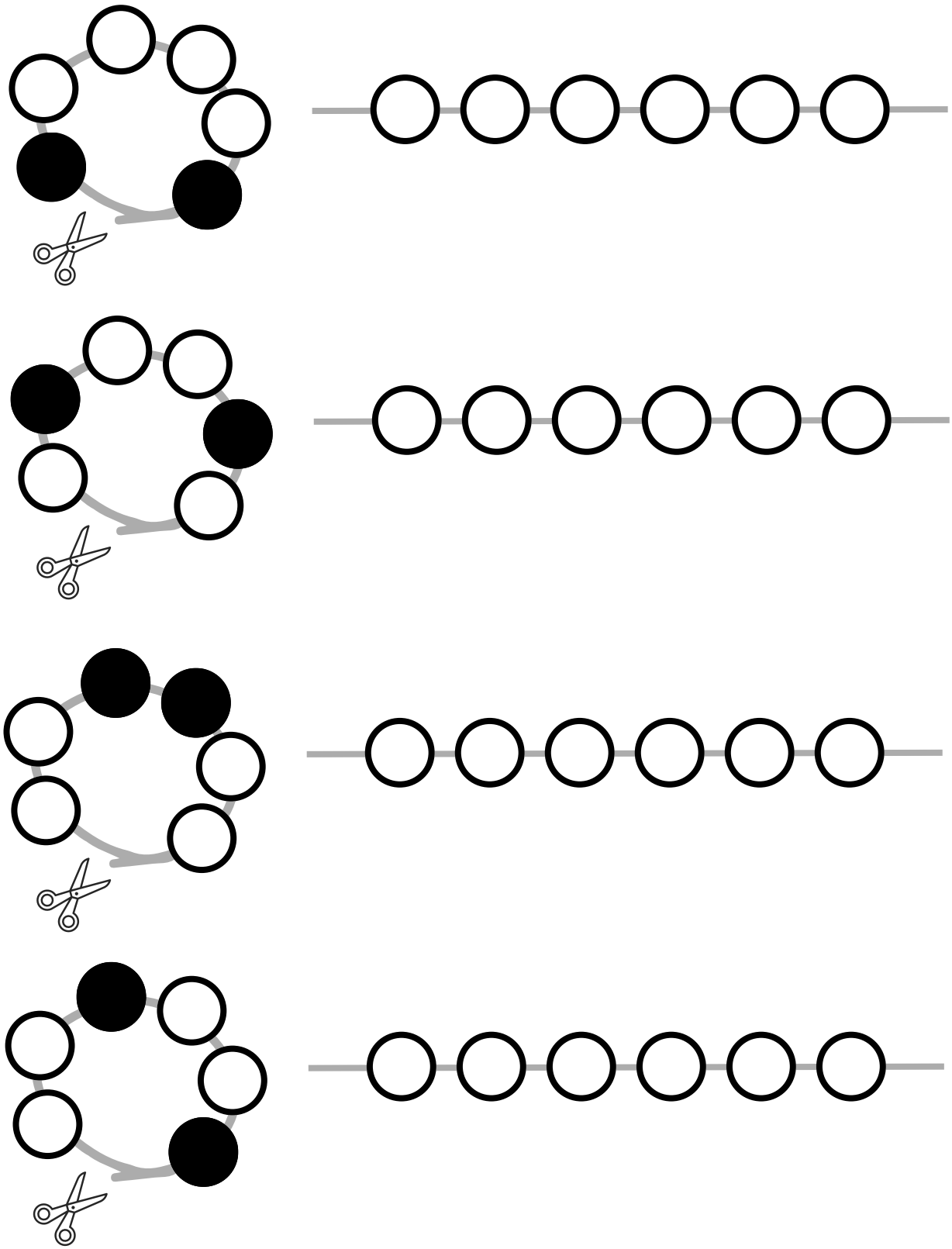

左の輪をハサミで切ったとき○と●の順番どうなりますか。
黒丸を鉛筆で塗りましょう。

くろまるをぬりましょう

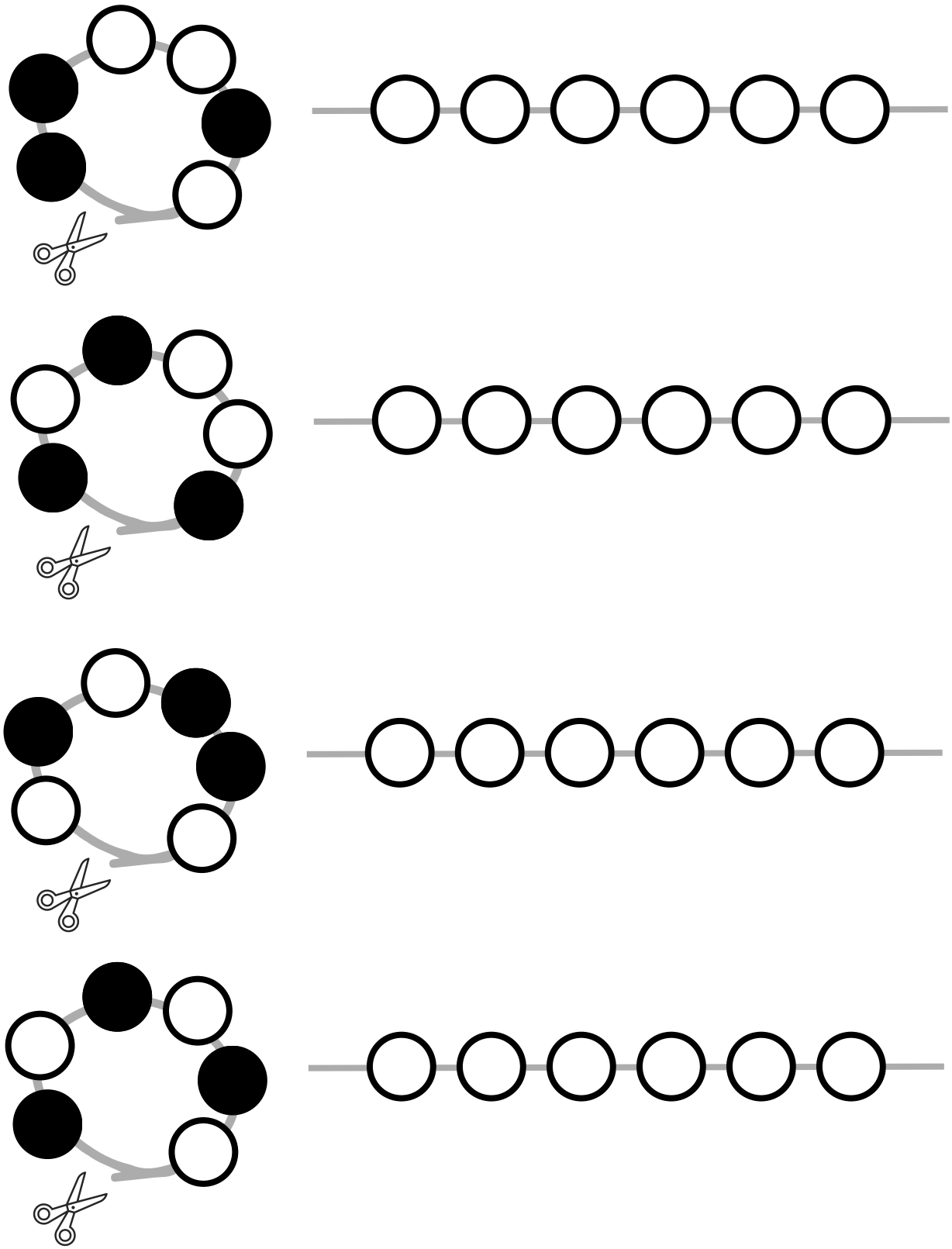

左の輪をハサミで切ったとき○と●の順番どうなりますか。
黒丸を鉛筆で塗りましょう。

くろまるをぬりましょう

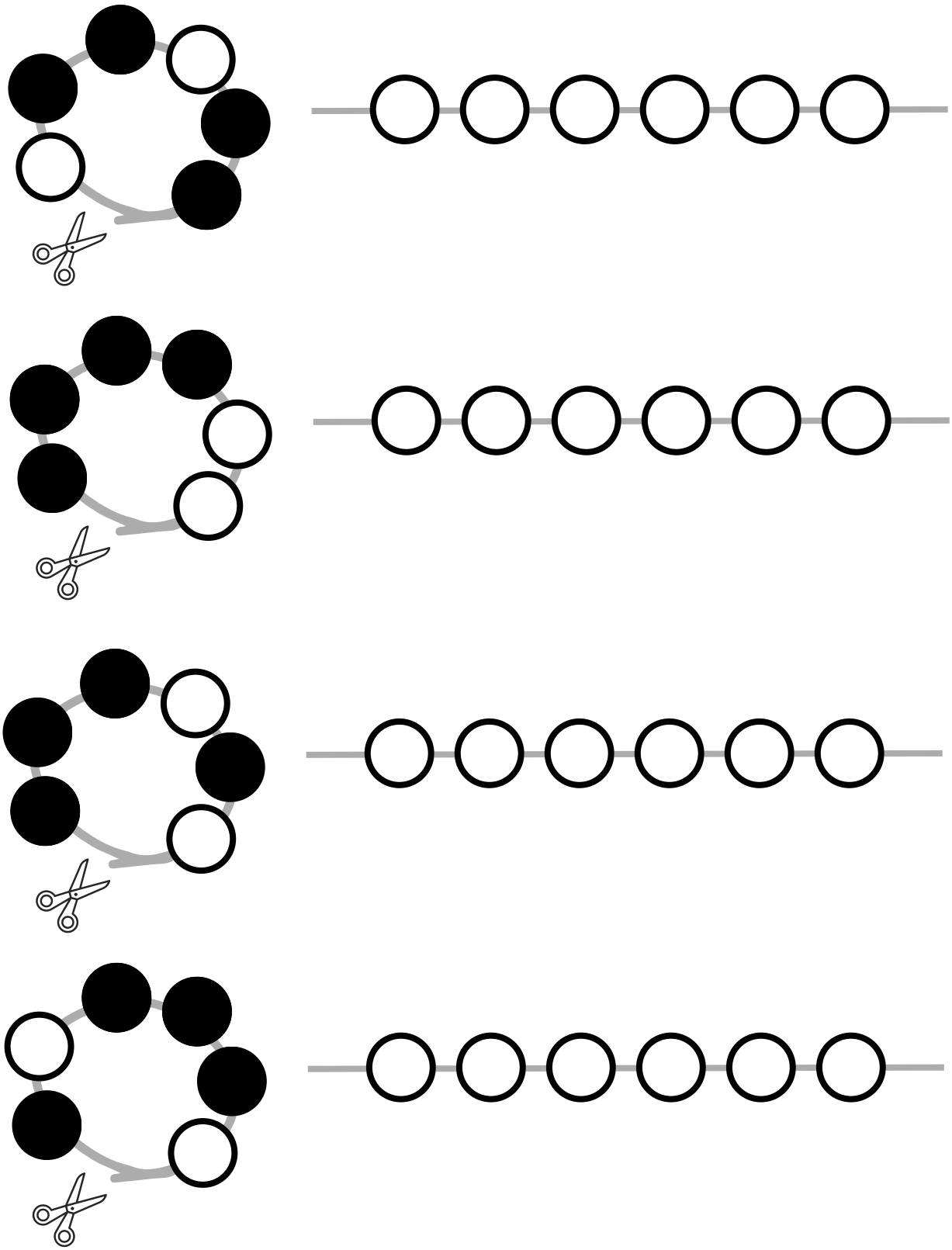

左の輪をハサミで切ったとき○と●の順番どうなりますか。
黒丸を鉛筆で塗りましょう。

くろまるをぬりましょう

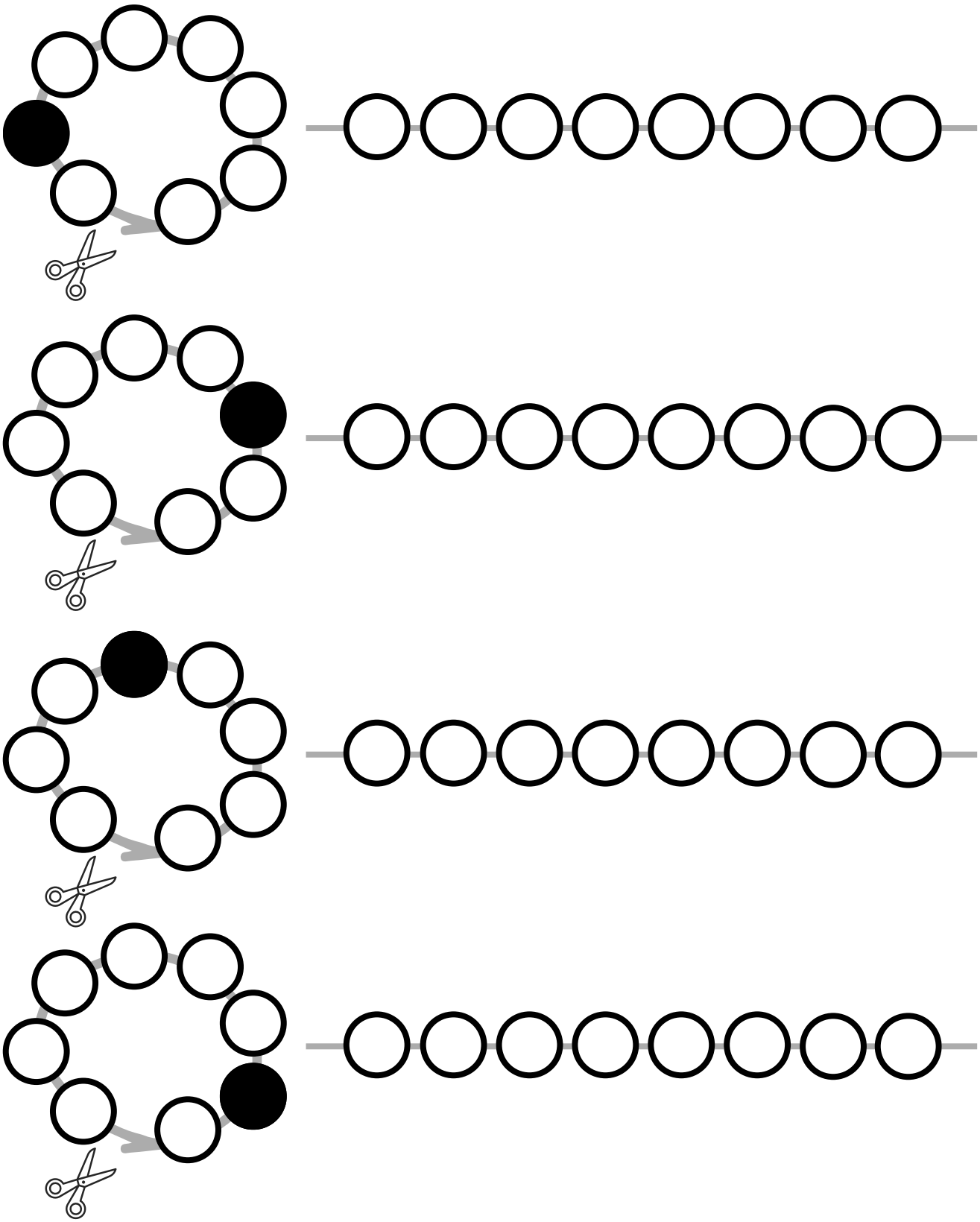

左の輪をハサミで切ったとき○と●の順番どうなりますか。
黒丸を鉛筆で塗りましょう。

くろまるをぬりましょう

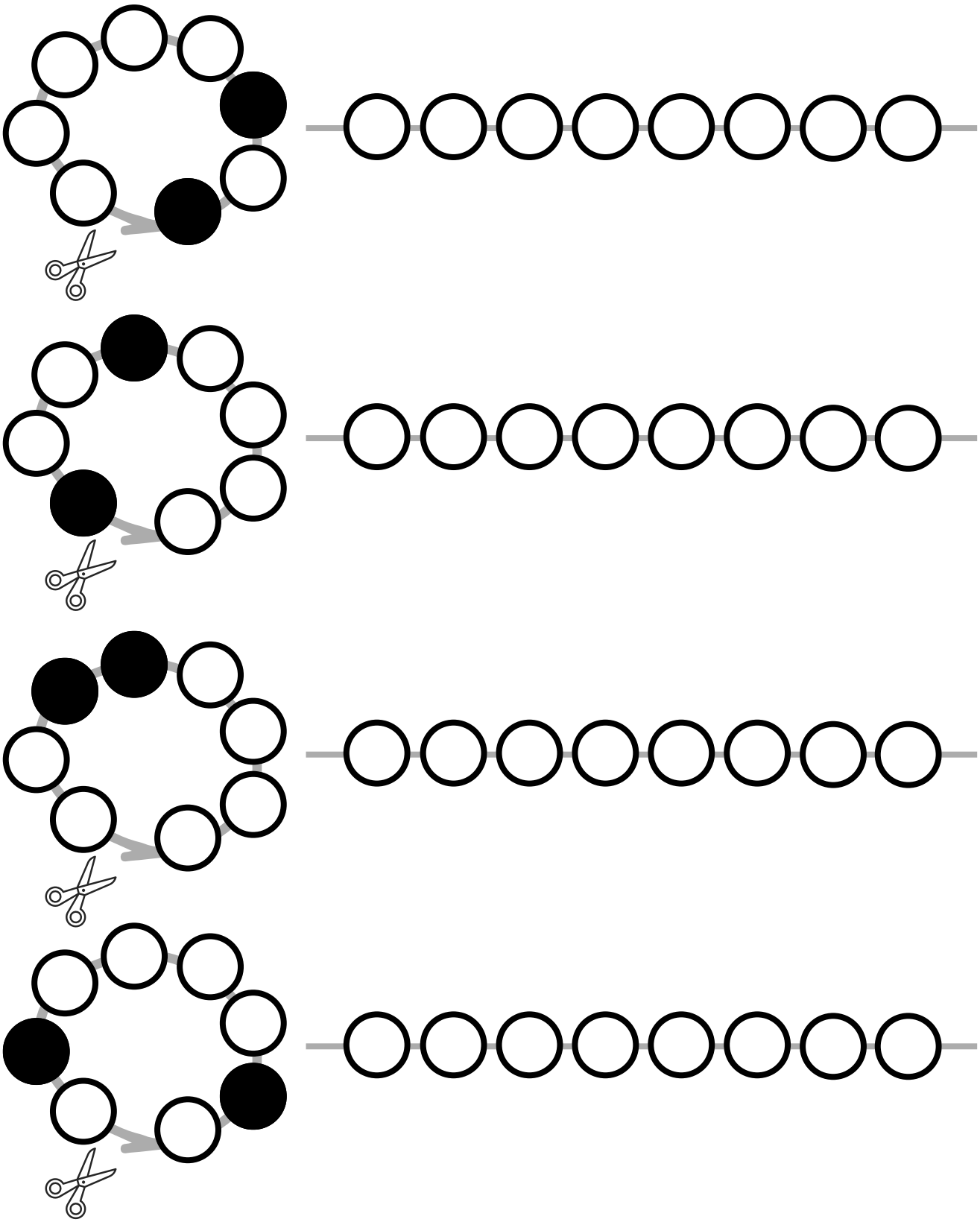

左の輪をハサミで切ったとき○と●の順番どうなりますか。
黒丸を鉛筆で塗りましょう。

くろまるをぬりましょう

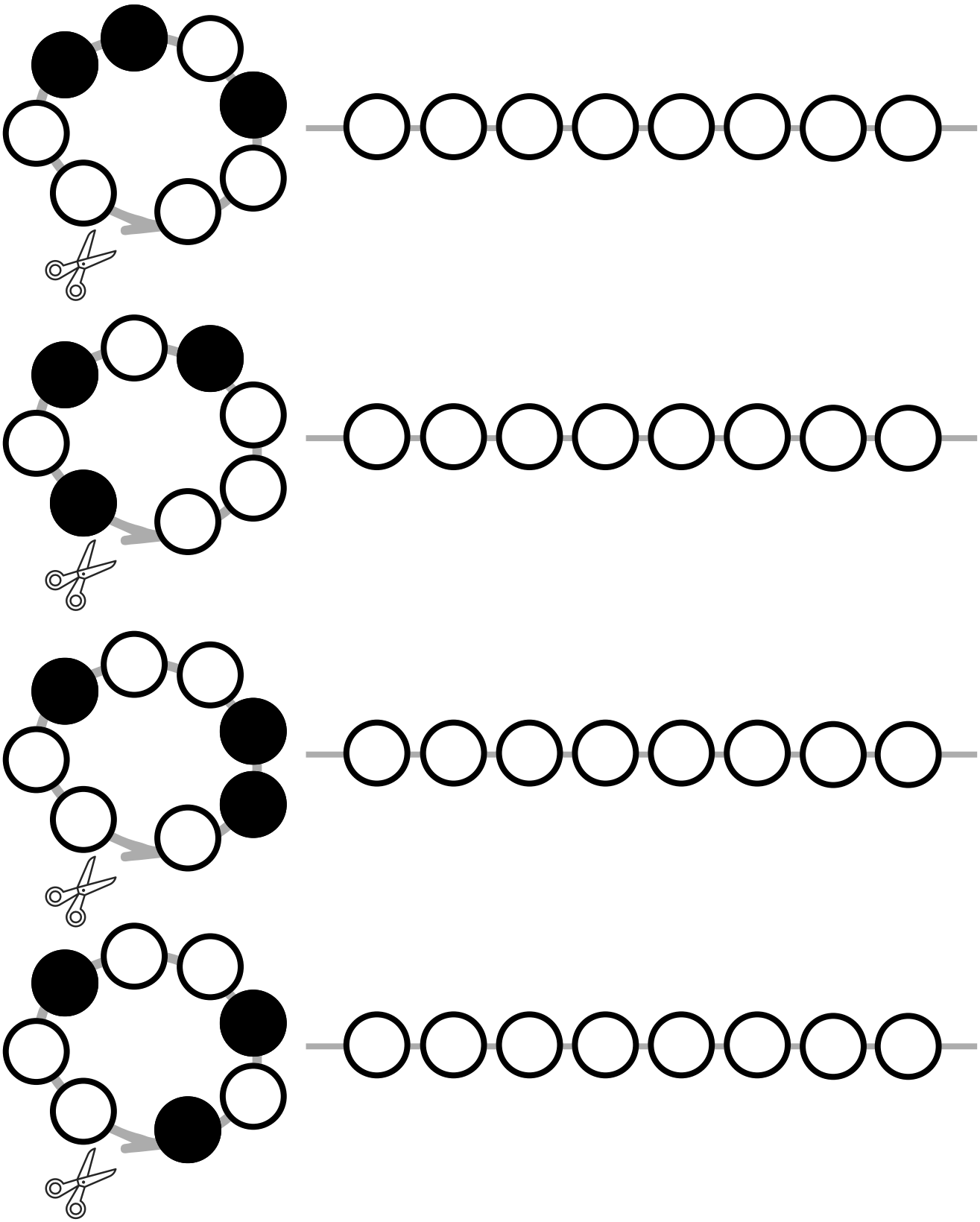

左の輪をハサミで切ったとき○と●の順番どうなりますか。
黒丸を鉛筆で塗りましょう。

くろまるをぬりましょう

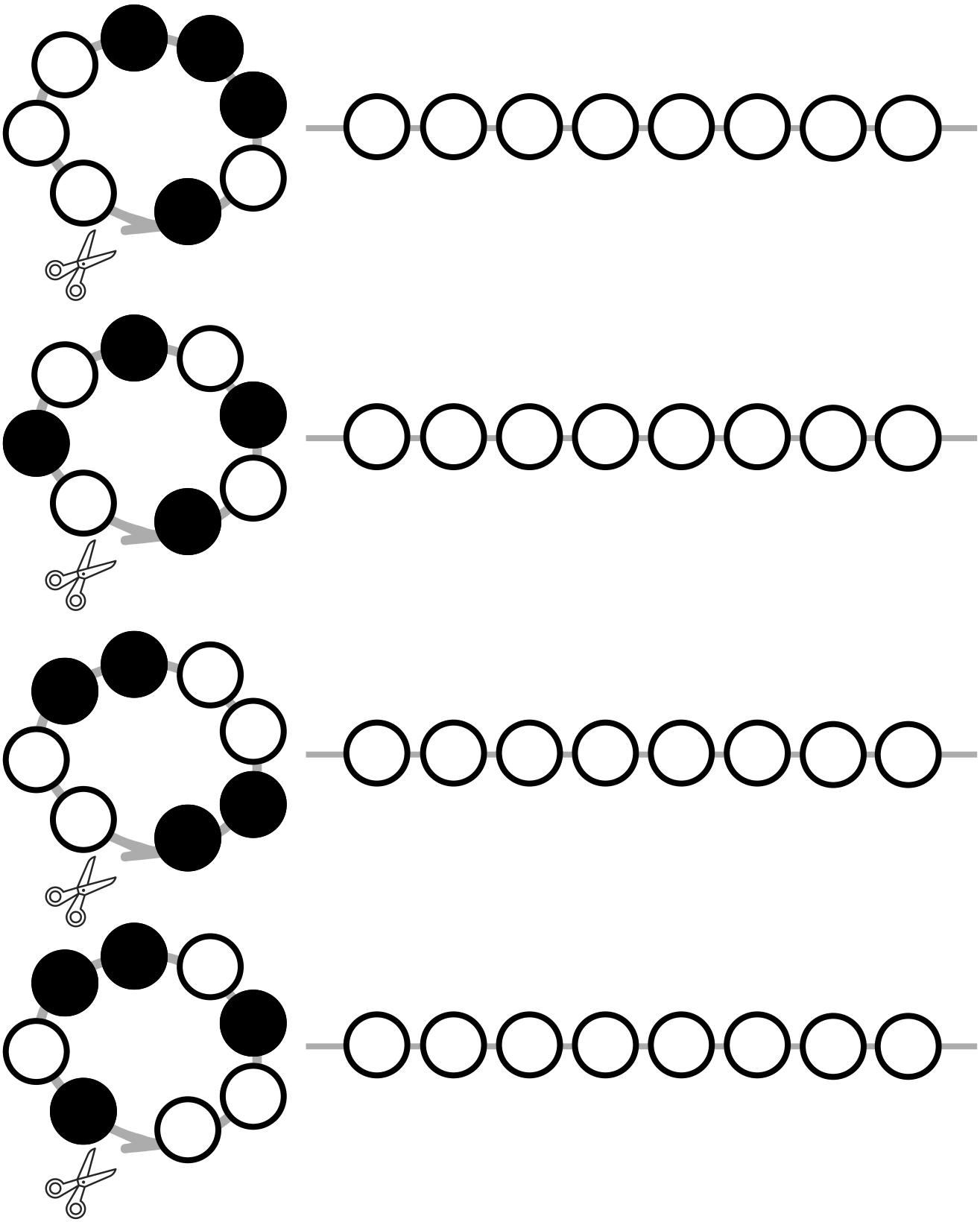

左の輪をハサミで切ったとき○と●の順番どうなりますか。
黒丸を鉛筆で塗りましょう。

くろまるをぬりましょう

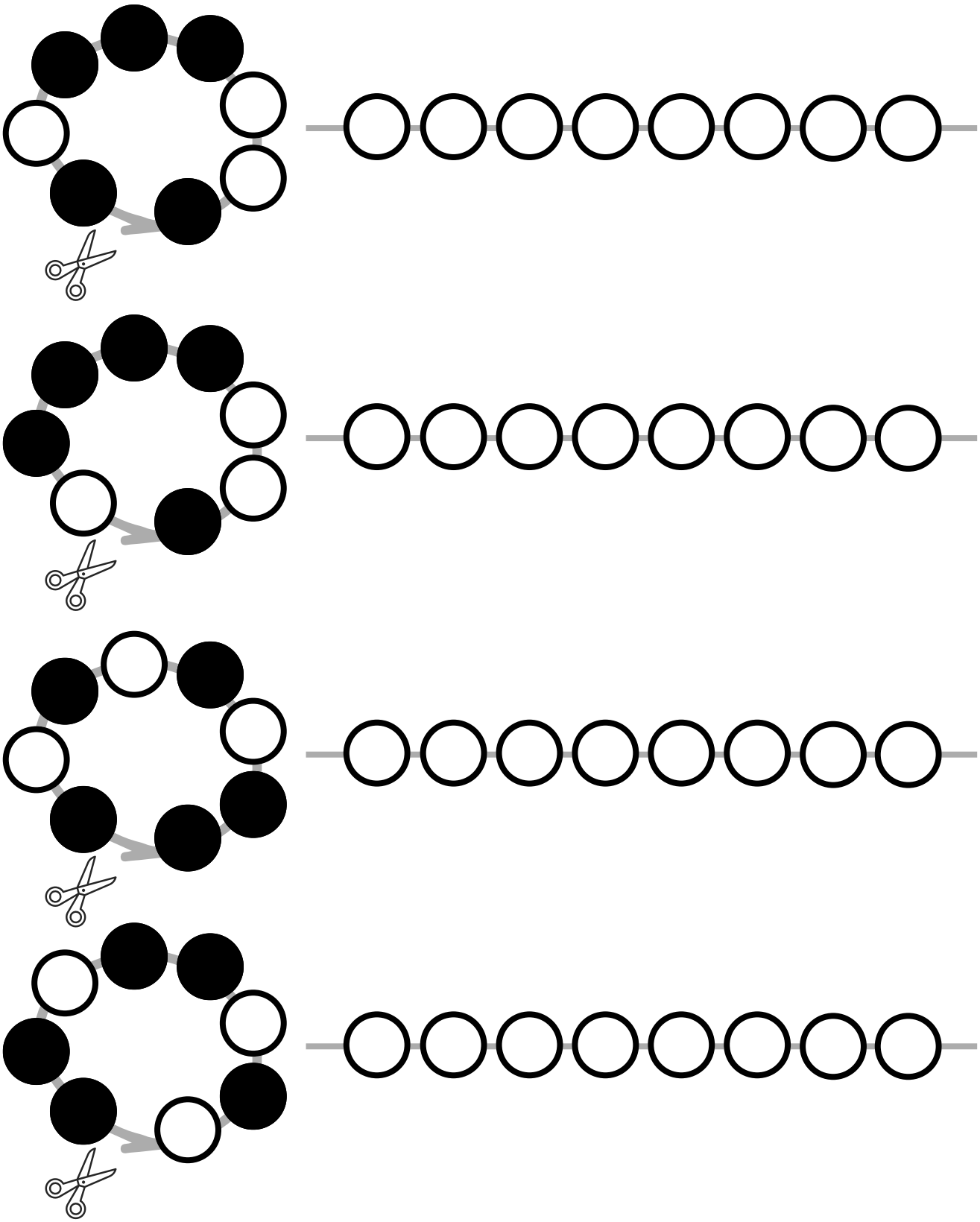

左の輪をハサミで切ったとき○と●の順番どうなりますか。
黒丸を鉛筆で塗りましょう。

くろまるをぬりましょう

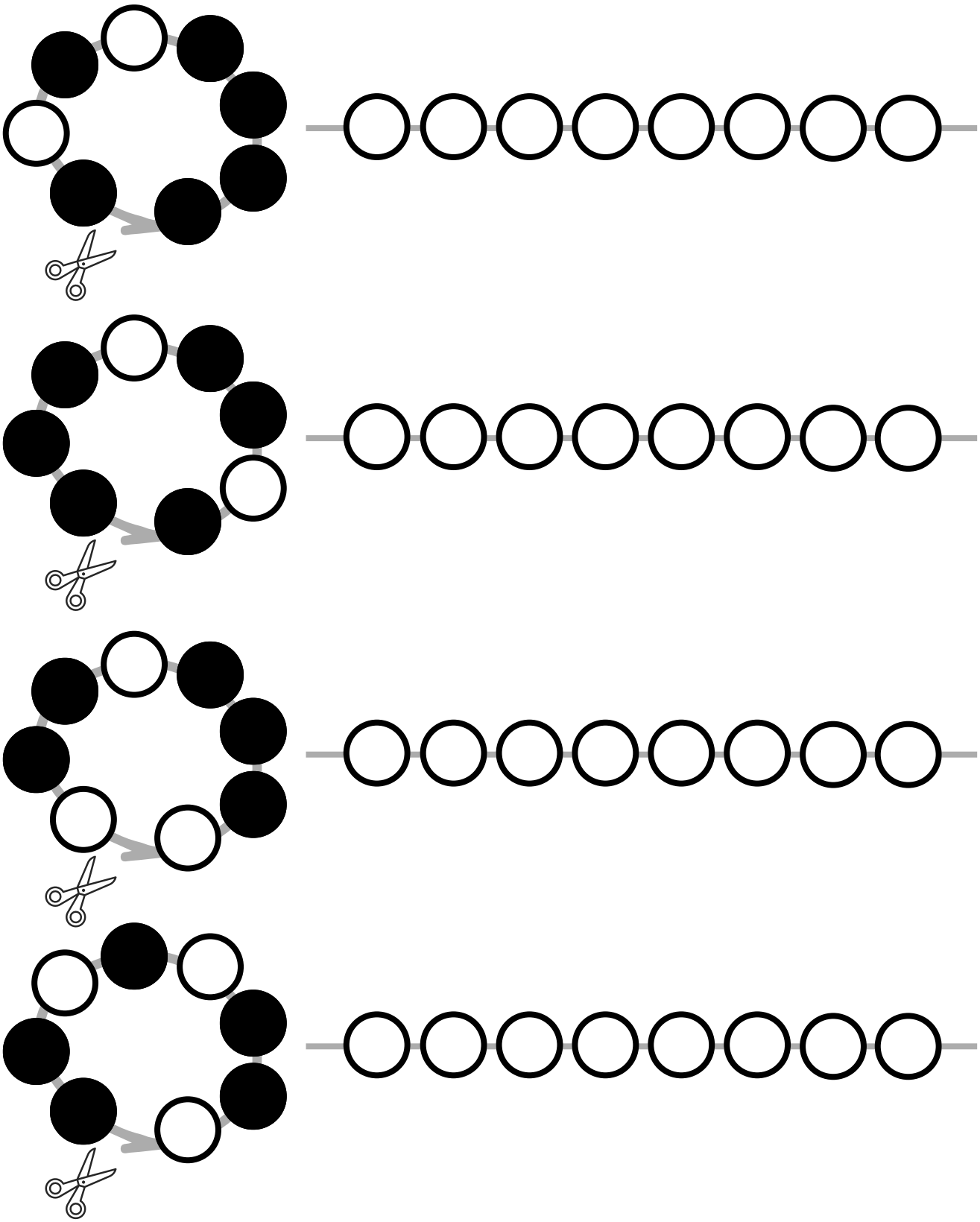

左の輪をハサミで切ったとき○と●の順番どうなりますか。
黒丸を鉛筆で塗りましょう。